SOCIAL STUDIES

(ENGLISH MEDIUM)

PART – A & B

Time: 3 Hours 15 Min Class: 10th Maximum Marks:80

Instructions:-

1) Read and understand the Question paper.
2) Answer the questions under PART-A on separate answer booklet.
3) Attach the given outline maps of India, World with the answer booklet of Part-A.
4) Write the answer to the questions under Part-B on the question paper it self and attach it to the answer booklet of Part-A.
5) Answer the questions from the given Three sections I, II, III of Part-A.
6) Follow the instructions of every section.

PART-A

Time: 2 hours 45 Minutes **Marks:60**

Section-I 6X2=12 Marks

Instructions:

i) This section contains Group-A and Group-B.
ii) From each group choose any three answers from 6 questions.
iii) Write the answers in one are two sentences.
iv) Each question carries 2 Marks.

GROUP-A

1) 70% of our surface water resources are polluted why?
2) What is the reason for providing midday meals in government schools?
3) "This is the land of our forefathers we have aright to it. If this is lost then we will only get spades and pickaxes, nothing else….." says Bavamahaliya can you explain the statement.
4) Give examples of the criterion for the measurement of human development?
5) Discuss the various islands in India?

6) Classify the seasons according to Indian calendar and write the months?

GROUP-B

7) Why did the black Americans begin the Civil Rights movements in 1960s?

8) What are the important developments that took place in the first half of the 20th Century?

9) Make a list of various reasons for the partition of the country?

10) How can you say that India has Federal polity?

11) Write about general elections in India?

12) Mention any two initiations of N.T. RamaRao?

SECTION-II 4x4=16 (Marks)

Instructions:

i) This section contains total 8 questions write any 4 questions.
ii) Write the Answers in 4-5 sentences.
iii) Each question carries 4 Marks.

13) Which are the major physiographic divisions of India contrast the relief of the Himalayan region with that of the peninsular plateau?

14) Writ e a letter to the concerned authority on the necessity to increase employment opportunities in rural areas?

15) Draw the Telangana map and locate Mahaboobabad and Nirmal?

16) Observe the following table and analyze it.

Table: Seat share of various political parties in 2014

Sl.No.	Political party	Won seats
1	Bharatiya Janata party (BJP)	282
2	Indian National Congress (INC)	45
3	Telugu Desam party (TDP)	16
4	Telangana RashtraSamithi (TRS)	11
5	Left parties (CPI + CPI (M))	10

17) Prepare a pamphlet on making Mahilamandals active in villages?
18) Give some suggestions for the implementation of code of conduct of Elections?
19) Analyze the relationship between the population density and geographical conditions of a particular area?
20) What is the result of anti-nuclear movement?

SECTION-III

Group-A 4x8=32 (Marks)

Instructions:-

i) This section contains Group-A and Group-B.
ii) From each group choose any two answers from 4 questions.
iii) Write the answers in 8-10 sentences.
iv) Each question carries 8 marks.

21) Give examples for different person can have different development goals?
22) Observe the information given in the table and analyses.
Table: Per person availability of food grains in India.

Year	Population (In millions)	Food grains production (in million tones)	Per person availability per day (grams)
1951	361	50.8	395
1961	439	82	469
1971	548	108.2	469
1991	846	176.4	510
2011	1210	232.07	454

23)

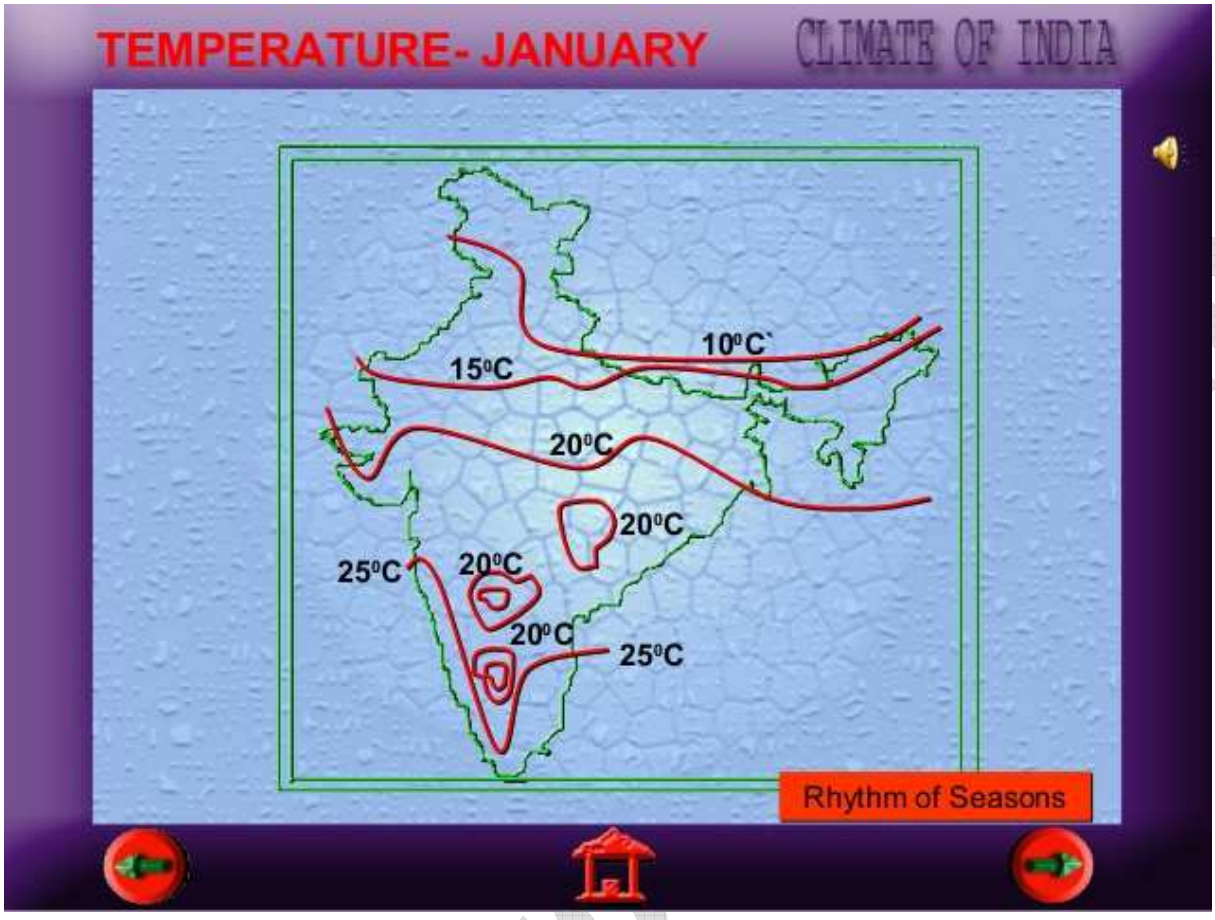

Read the below map and answer the following?

i) Find some places with an average of in 15% temperature?

ii) What would be the range for the average temperature in the coastal region of Tamilanadu, Kerala and Karnataka?

iii) What would be the average temperature of central India?

iv) Close to the line showing places where average temperature in 25°c, there is a small circle of places on 20°c. How is this possible.

24) Locate the following in the given amp of India?

a) The monsoons first enter into India into this state.

b) The Great Indian Desert

c) Mahadev hills.

d) Patlioun.

GROUP-B

25) Integration of various princely states into the new Indian nation was a challenging task discuss.

26)

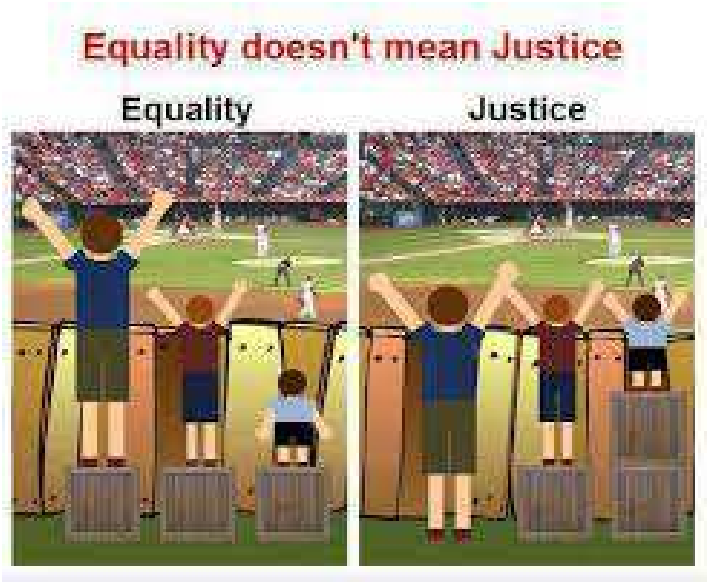

Discuss the idea of equality and justice as shown in this picture

27)

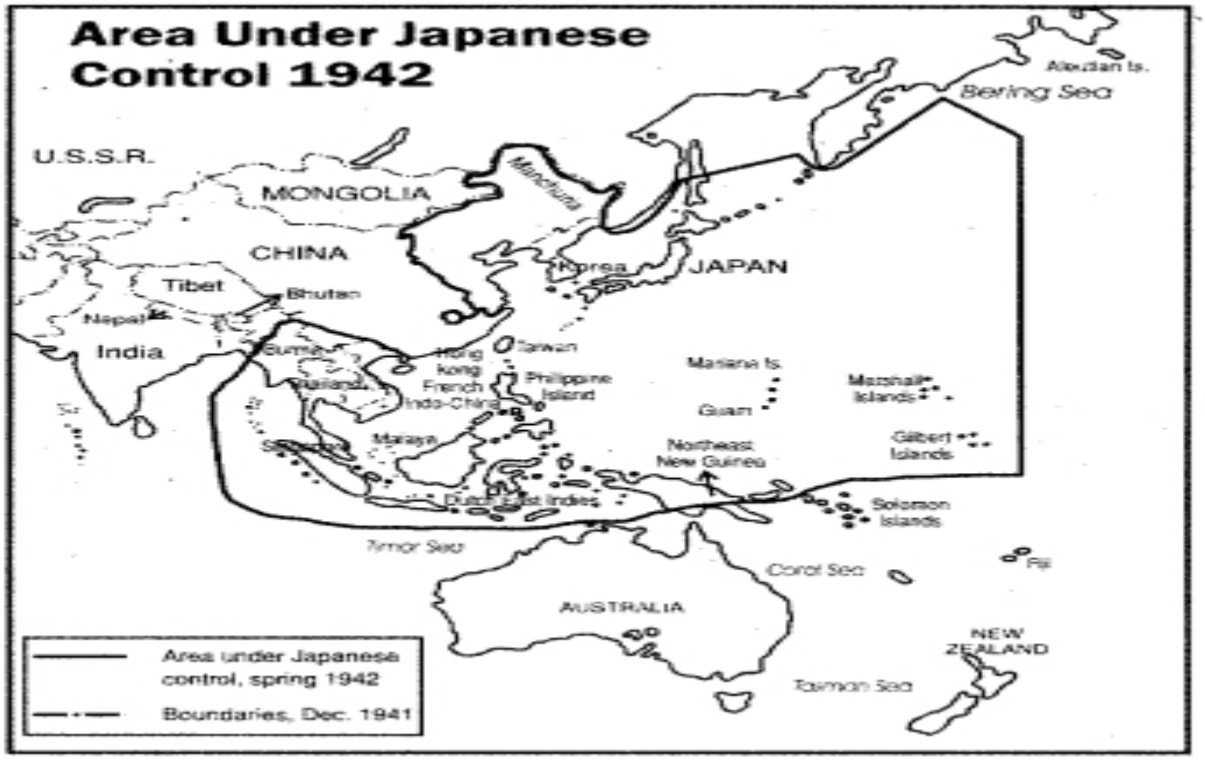

Observe the following map and answer the following questions

a) neighboring country of India was occupied by Japan?

b) What is Dutch India called now?

c) Most of the are under control of Japan is a part of which ocean?

d) Which Chinese region was under control of Japan.

28) Locate the followings in the given map of world.

1)Jarmany 2) Mayanmar 3) Austriliya 4) South Africa

PART-B

Time:- 30 Minutes **Marks:20**

Note:-

1) Answer all the questions.

2) Each question carries 1 Mark

3) Answer are to be written in the question paper only.

4) Marks will not be awarded in case of over-written, rewritten or erased answers.

5) Write the CAPITAL LETTERS (A, B, C, D) showing the correct answer for the following questions in the brackets provided against each questions.

1) Dhavari slum is locate d in this city ( )

A) Delhi B) Mumbai C) Ahmedabad D)Kolkatha

2) This is not practiced on dry lands ( )

A) Crop rotation B) Water harvesting

C) cultivation of millets D) cultivation of paddy

3) Indian lies totally in ..... ( )

A) Northern hemisphere B) Southern hemisphere

C) Northern, southern hemisphere D) None of the above

4) Per capita income is calculated in ..... ( )

A) Euros B) Us dollars C) Rupees D) Dinars

5) The prime economic activity of India is..... ( )

A) Industry B) Service C) Agriculture D)All the above

6) 'Climograph' shows the following..... ( )

A) Temperature and Rainfall B) Temperature and Humidity

C) Pressure and Rainfall D) Humidity and pressure

7) The turning of water into vapour is know as .... ( )

A) Condensation B) Evaporation C) Precipitation D) Humidity

8) This is related to PDS..... ( )

A) Self help groups (SHG) B) Banks

C) Rythee Bazar D) Ration shop

9) The supreme court held that one of the following of the constitution Includes the right of pollution free water and air for full enjoyment of life. ( )

A) Political right B) Legal right

C) Right to life D) Directive principles

10) The northern boarder of the Deccan plateau is..... ( )

A) Satpura Range B) Mahadev Range

C) Kaimur Range D) A portion of Maikal Range

11) The reason for suicides of farmers were..... ( )

A) Due to drought B) Failure of crops

C) Loss of livelihood D) All the above

12) Narmada BachaoAndolan was led by..... ( )

A) Baba Ramdev B)SundarlalBahuguna

C) Medhapatkar D) Anna Hazare

13) The party came to power in center, immediately after the end Of emergency was..... ( )

A) Congress party B) SiromaniAkalidal

C) Commuknist party D) Janatha party

14) The congress won with a rocord margin in 1971 due to ..... ( )

A) AmiriHatao B) BetiBachao – Betipadhao

C) BimariHatao D) GaribiHatao

15) For a recognisation of national partyi how many M.P. seat and in how many states a party should win .... ( )

A) 10 MP Seats: 4 States B) 10 MP Seats; 5 States

C)11 MP Seats; 4 States D) 11 MP Seats; 5 States

16) The words those emphasized the values of secularism and Socialism of the preamble were..... ( )

A) Directive principles of state policy

B) Democracy and Republic

C) Equality, Liberty, Justice

D) Fundamental Rights

17) In Hyderabad, which party led struggle of farmers of Telangana ( )

A) Congress B) N.G. Ranga C) Communist D) Muslim League

18) The Soviets in USSR are the councils of..... ( )

A) Officers, Soldiers, Traders B) Peasants, Workers, Soldiers

C) Landlords, Tenants, Teachers D) Nobles, Kings, Landlords.

19) What is the most Significant result of the February revolution in Russia? ( )

A) Abdication of the Tzar

B) Women empowerment

C) End of World War-I

D) Lenin came into power

20) Privy purse was given to..... ( )

A) Take up welfare programmer in princely states

B) Encourage revolts in princely states

C) Wage a war against princely states

D) Meet the personal expenses of royal families of Princely states

----------End----------