SOCIAL STUDIES

(ENGLISH MEDIUM)

PART – A & B

Time: 3 Hours 15 Min Class: 10th Maximum Marks:80

Instructions:-

1) Read and understand the Question paper.
2) Answer the questions under PART-A on separate answer booklet.
3) Attach the given outline maps of India, World with the answer booklet of Part-A.
4) Write the answer to the questions under Part-B on the question paper it self and attach it to the answer booklet of Part-A.
5) Answer the questions from the given Three sections I, II, III of Part-A.
6) Follow the instructions of every section.

PART-A

Time: 2 hours 45 Minutes **Marks:60**

Section-I 6X2=12 Marks

Instructions:

i) This section contains Group-A and Group-B.
ii) From each group choose any three answers from 6 questions.
iii) Write the answers in one are two sentences.
iv) Each question carries 2 Marks.

sakshieducation.com

GROUP-A.

1) What is the difference between physical capital and working capital.
2) What is sustainable development?
3) Name any two factors that influence climate and weather.

Observe the table and answer the following question.

S no	Name of the range	Average height	Special features
1	The great Himalayas	6100 mts	Composed of Ice and snow cover. glaciers are found.
2	The middle are lower are Himachal Himalayas	3500 to 4500mts	Composed of highly compressed rocks pirpanjalmahabharat ranges are there famous for hill station.
3	The shivaliks	600 to 1500 mts	Different names in different regions

4) What are the names of the three Himalayan ranges?
5) Where do we find Dehra dun and patlidun?
6) Write your comment on organic faming?

GROUP-B

7) What will be the consequences of the world war that may happen after the second world war?
8) Write a brief note on the assassination of Gandhiji?
9) Write t he role of Dr. B.R. Ambedkar in preparing the draft Constitution of India?
10) Write any two differences of local party and National party?
11) Write about the states Reorganization Act-1956?
12) Telecom revolution has brought a hange several changes in human life now a days explain them?

SECTION-II 4x4=16 (Marks)

Instructions:

i) This section contains total 8 questions write any 4 questions.

ii) Write the Answers in 4-5 sentences.

iii) Each question carries 4 Marks.

13) What are the differences between organized and unorganized sectors in employment?

14) Write a bout the similarities and differences between east coastal plains and west coastal plains.

15)

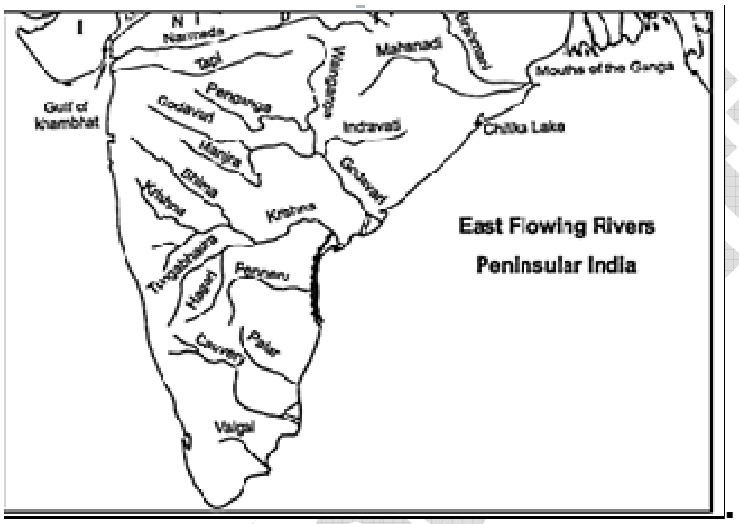

Observe the map and answer the questions a & b?

a) Name the two rivers that flow into Arabian Sea?

b) Through which state, river, Tungabhadra flow?

16) Write about Chipko movement?

17) Write a letter to the concerned officer, highlighting the election malpractices in your constituency?

18) Which qualities of LalBahadurShastri do you like? Why?

19) Why did all congress ministries in 1939?

20) Write any two slogans that revealed the aspiration of separate Telangana State.

SECTION-III 4x8=32 (Marks)

Instructions:-

i) This section contains Group-A and Group-B.

ii) From each group choose any two answers from 4 questions.

iii) Write the answers in 8-10 sentences.

iv) Each question carries 8 marks.

21) Describe the relationship between increase in food production and food security?

22) Read the text following paragraph and comment on Indian Climate and the Himalayas?

The formation of the Himalayas influences the climate in various ways these act as barriers protecting the great plains of India from the cold winds of central Asia during severe winter. The Himalayas are the reason for summer rains and monsoon type climate in regions that are beyond the western Ghats of India, in its absence this region would have remained drier.

23)

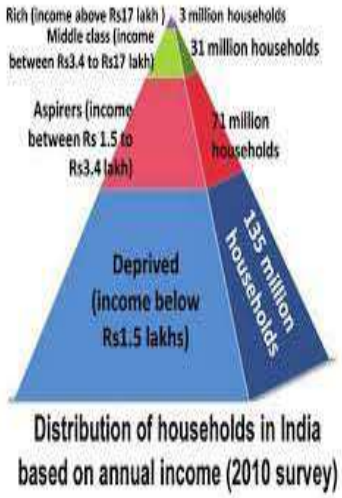

Observe the following graph diagram and comment on it.

Distribution of households in India based on annual income (2010 survey)

24) Locate the following in India map?

a) Panjab 2) Sardarsarovar project 3) Utter Pradesh 4) Kerala.

GROUP-B

25) Compare different points of view about Great depression which one would you agree with? Why?

26)

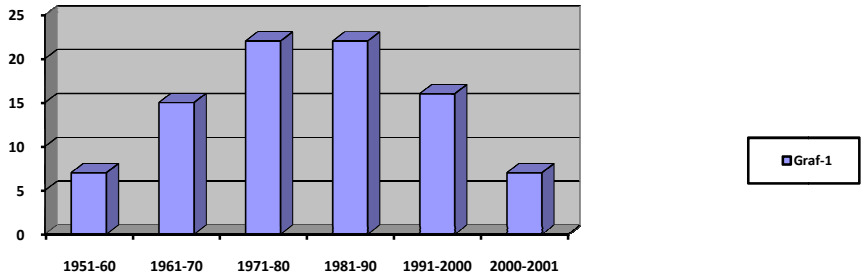

Read the following Bargraph and give the answers to the following questions.

Graph-1: Since the Constitution was Came into force on 6th January 1950 till 2013 nearly 99 amendments were made.

a) How many constitutional amendments were made during 1951-60?

b) In which period, maximum constitutional amendment were made?

c) In which decades, equal amendment were made?

d) How many amendments were made up to 2013?

27) Read the following paragraph and write your opinion.

Even in the overall educational attainment, Telangana remained behind coastal Andhra the literacy rate in 2001 in Telangana was 53% but in Andhra it was 63% during the same period literacy rates, were further less among the poor and socially deprived section of Telangana.

28) Locate the following in countries the given map of world.

1) The USSR 2) Atlantic Ocean

3) Narway 4) River Nizar

sakshieducation.com

PART-B

Time:- 30 Minutes **Marks:20**

Note:-

1) Answer all the questions.

2) Each question carries 1 Mark

3) Answer are to be written in the question paper only.

4) Marks will not be awarded in case of over-written, rewritten or erased answers.

5) Write the CAPITAL LETTERS (A, B, C, D) showing the correct answer for the following questions in the brackets provided against each questions.

1) Himadriis known as……. ( )

A) Greater Himalayas B) Lesser Himalayas C) Shivaliks D) Outer Himalayas.

2) The State which is spending more from the state budget on education ( )

A) Himachal Pradesh B) Bihar

C)Gujarat D) Karnataka

3) The Value of all final goods and services produced within a country during a particular year is called ( )

A) Gross National product B) Net national product

C) Percapta income D) Gross Domestic product

4) The period of retreating monsoon in India is ( )

A) November – December B) Mid May – mid August

C) Mid June – Mid September D) April – June

5) One of the following is not a coarse cereal ( )

A) Jower B) Raji C) Bajra D) Wheat

6) In a series of rulings, the Supreme court of India had ordered all public transport vehicles to use the fuel ( )

A) Diesel B) Petrol

C) Compressed Natural Gas D) Kerosene

7) This is not a tributary of river Ganga ( )

A) Sutlej B) Son C) Yamuna D)Gandak

8) This river has twin sources ( )

A) Bramhaputra B) Indus C) Ganga D) Godavari

9) The Bengal famine in……., for instance took a way a bout 3 to 5 Million peoples lives in and around Bengal, Assam and Orissa ( )

A) 1960-62 B) 1943-45 C) 1955-57 D) 1976-78

10) The environments source function is to ( )

A) Provide natural resources B) Pollute natural resources

C) Prevent natural disasters D) Cause natural disasters

11) The significance of June 2nd2014 is ( )

A) Formation day of Jharkhand B) Nuclear bomb blaslt

C) Bhopal gas leakage D) Appointed day of Telangana

12) Which of the following is a branch of Germany's secret police force? ( )

A) Castopo B) Gestopo C) Starmpo D) Trupers

13) Mahatma Gandhi decided to launch his third major movement against British Rule ( )

A) Champaran B) VandeMathram Movement

C) Quit India movement D) Non-Co operative movement

14) A "Drafting Committee" was set up under the chairman ship of ( )

A) Dr. Rajendra Prasad B) Sarojini Naidu

C) Dr. B.R. Ambedkar D) DurgabaiDeshmukh

15) We celebrate voters Day on ( )

A) January 1st B) January 26th

C) January 25th D) January 30th

16) In India ( )

A) 23 States and 7 Union Territories B) 29 States and 8 Union Territories

C) 28 States and 8 Union Territories D) 28 States and 7 Union Territories

17) Operation Blue star was conducted in this year ( )

A) 1968 B) 1969 C) 1984 D) 1971

18) Electorate means ( )

A) People B) Children

C) Body of voters D) Govt. Officials

19) The Telangana language was drawn from ( )

A) Deccani B) Urdu

C) Kannadi D) All the above

20) Telecom revolution was initiated by ( )

A) Indira Gandhi B) P.V. Narsimha Rao

C) A.B. Vajpayee D) Rajiv Gandhi.

----------End----------

sakshieducation.com