SSC PUBLIC EXAMINATIONS: JUNE-2021
SOCIAL STUDIES – PAPER – I & II
MODEL PAPER – 3
(English Medium)

Time: 3.00 Hrs. **Max.Marks :100**

Instructions:

1. 15 Minutes are allotted for reading the question paper in addition to 3.00 hours for writing the answers.
2. All answers should be written in the separate answer booklet.
3. There are four sections in the question paper.
4. There is internal choice in Section-IV.

SECTION – I **12 x 1 = 12 M**

Note: 1. If any question is answered more than once in this section, the earlier answer will only be considered.
2. Answer all the questions.
3. Each question carries 1 mark

1. The Tributaries of the Indus river are ……
   a) Jhelum b) Chenab c)Beas d) Ravie)…….
2. Which is not the Purvanchal Hills?
   a) Mizo Hills b) Khasi hills c) Niligiri Hills
3. What is Doab ?
4. Define the term "Multiple Cropping"?
5. What is Arab spring
6. Write slogans on ecological balance
7.

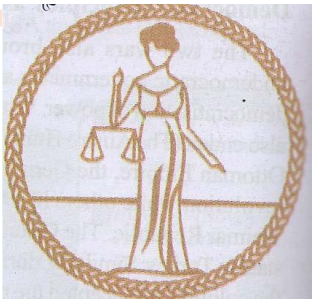

What this picture denotes :

8. Based on the first pair fill the second one
   Germany: Hitler Italy:……..
9. Founder of Telecom Revolution in India?
10. What is Anti Arrack Movement?
11. Arrange in chronological order.
    I. Civil disobedience movement
    II. Formation of Muslim League Party
    III. Separate Electories for Muslims were implemented?
12. Who was last Viceroy of India?

SECTION – II **8 x 2 = 16 M**

Note : 1. Answer all the Questions.
2. Each Question carries 2 Marks

13. Write about Indira Point ?
14. Draw a "Pie-graph" based on the given information sector.

Sector	1972-73
Agriculture	74%
Industry	11%
Services	15%

15. Jaipur is hotter than Leh. Explain
16.

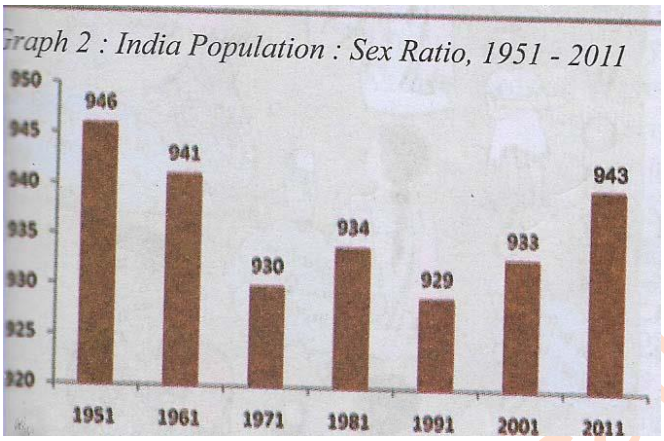

Observe the graph and answer the questions below.

Sex-Ratio: 1951-2011

a) In which year, sex ratio is too high
b) In which year, least sex ratio is recorded
c) How was the sex ratio calculated
d) How many times the female number is recorded more than 935?

17. Write about Tebhaga Movement ?
18. What are the differences between American Judiciary System ?
19. "The tribal languages were ignored during States Re-organization in 1956" Comment?
20. "Whether coalition Governments successful in present Scenario" Justify your answer.

SECTION – III **8 x 4 = 32 M**

Note : 1. Answer all the Questions.
2. Each Question carries 4 Marks

21. How human activities responsible for Global warming.
22. Write some of the Welfare schemes introduced by Government of AP to improve Quality Education and enrollment in schools.about

23.

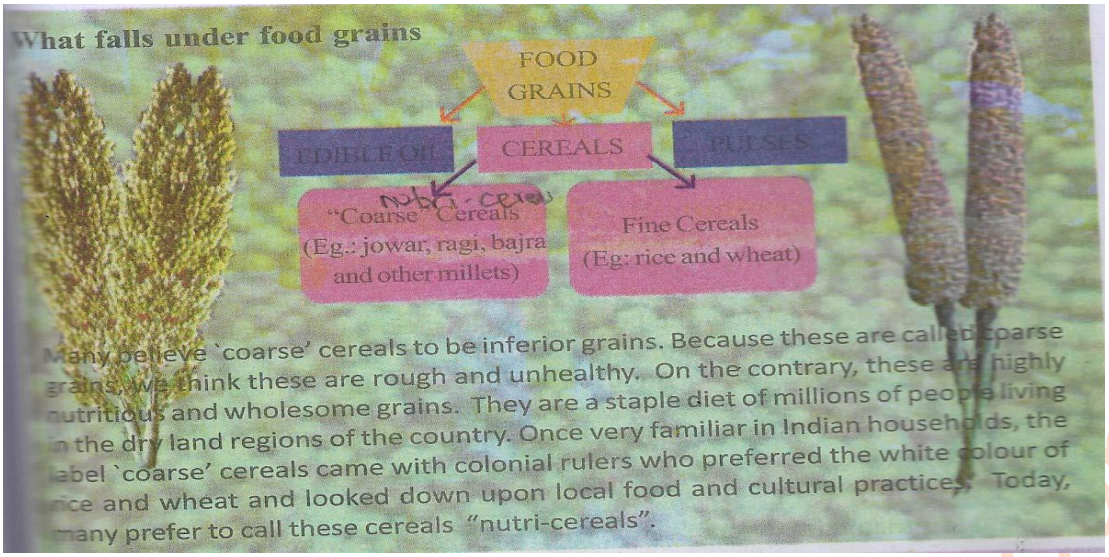

Observe the pictures and answer questions.

a) Jowar belong to which category of food grains.
b) Give examples of fine cereals.
c) Give examples of Coarse cereals.
d) Which coarse cereals used mostly in AP.

24. Draw the Pyramid of Indian Settlements in hierarchy and write your opinion.

25. What are the various reasons for the partition of India and Pakistan.

26. Suggest some measures to control Corona Virus in Andhra Pradesh and write about Corona Vaccine role in controlling spread of Corona Virus.

27. Write about Article 370 and its abolition in India.

28.

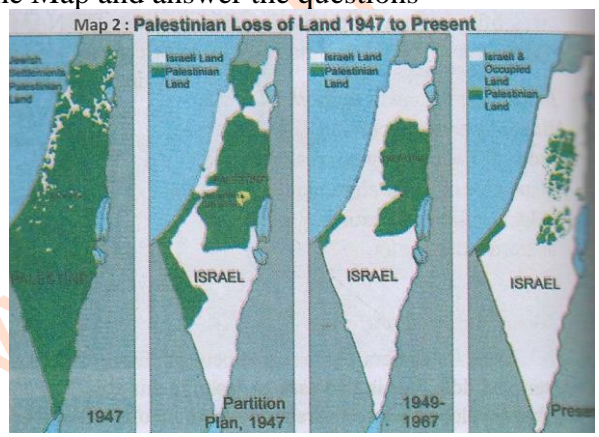

Observe the Map and answer the questions

a) What is depicted in the Map ?
b) Who was the leader of Palestine Liberation Organization.
c) Which Country occupied Palestine?
d) Which Country formed in 1947 by UNO?

SECTION – IV **5 x 8 = 40 M**

Note: 1. Answer all the Questions.
2. Each Question carries 8 Marks

29. Explain the importance of Himalayas to Indian agriculture.

(or)

Explain about Climate controls in India?

30. What is the role of Information Technology on Globalization?

(or)

What changes are taken place in Indian Agriculture?

31.

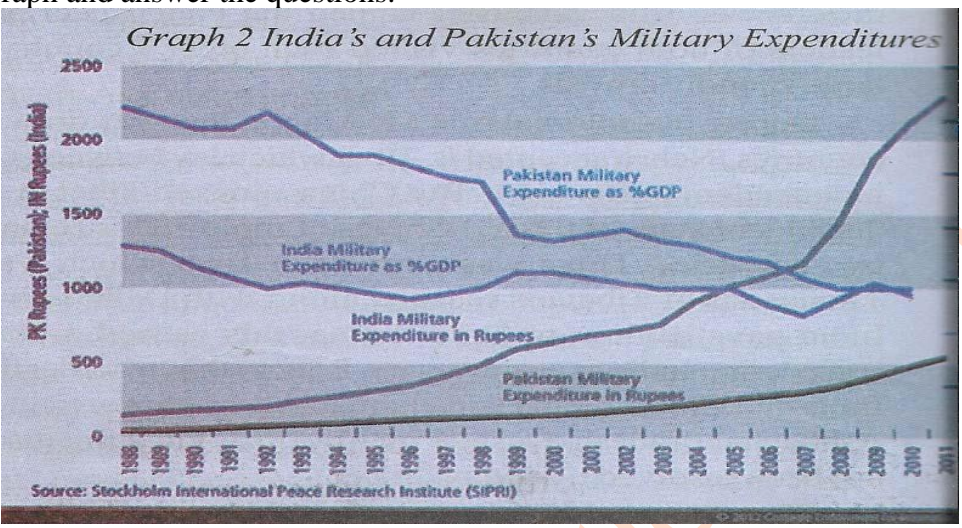

Observe the graph and answer the questions.

a) What does the graph explain?
b) Which Country military expenditure more.
c) How many wars fought between India and Pakistan so far?
d) Which conflict is more between India and Pakistan?

(or)

"Right to Information is very powerful weapon in the hands of a common people like us" Justify your answer.

32. Read the given data to answer the questions

S.No.	Concepts	Incidents occurred
1	Right to Vote	Switzerland women got in 1971
2	Election symbols	To assist the illiterate
3	Viceroy of Congress	1952,1957,1962 Elections
4	Andhra Maha Sabha	To unite Telugu speaking people in Madras Presidency
5	DMK	Tamilnadu

a) What was happened in 1971 in Switzerland?
b) What is the use of election symbols?
c) For which state the DMK party belongs to?
d) What is the use of Andhra Mahasabha?

(or)

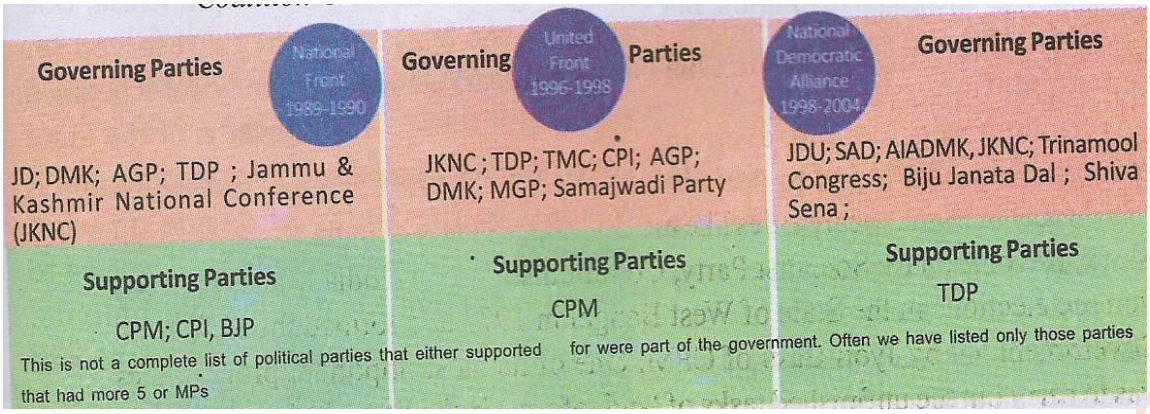

Answer the following questions based on the graph given below.
Coalitions Govts and some Political parties from 1980's

a) Which parties was part of National Democratic alliance Govt.

b) Which parties was part of the National Front Government.

c) What is the tenure of the United Front Govt.?

d) Which aspect that the above Pie charts shows?

33. Mark the following on the Outline map of India.

a) The Southernmost tip of India.

b) The State which has schooling revolution

c) The Sir car coast.

d) Niligiries.

(or)

a) International Court of Justice City?

b) Head quarters of WHO

c) The Country which withdraw from second world war

d) Germany

www.sakshieducation.com